Name _____ Addition

Adding to seven

Time to Brush

Add.

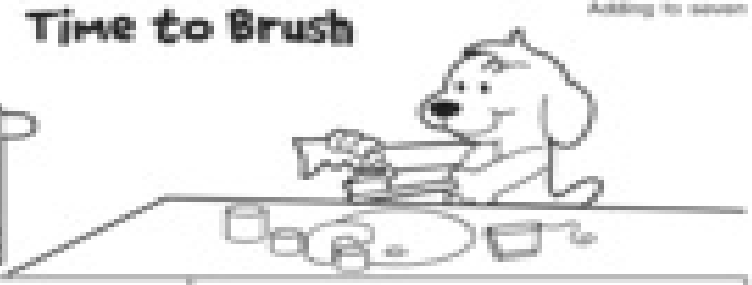

Believe: 7 + 0 and 0 + 7 have the same answer. What is it? Show how you know.

1 + 4 = _____	3 + 3 = _____
6 + 0 = _____	2 + 5 = _____
2 + 3 = _____	4 + 2 = _____
4 + 3 = _____	6 + 1 = _____

© The Math Teacher's Resource Company® | 800.868.9092 | www.tmtrc.com