SYMMETRY

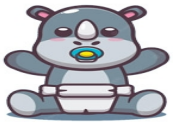

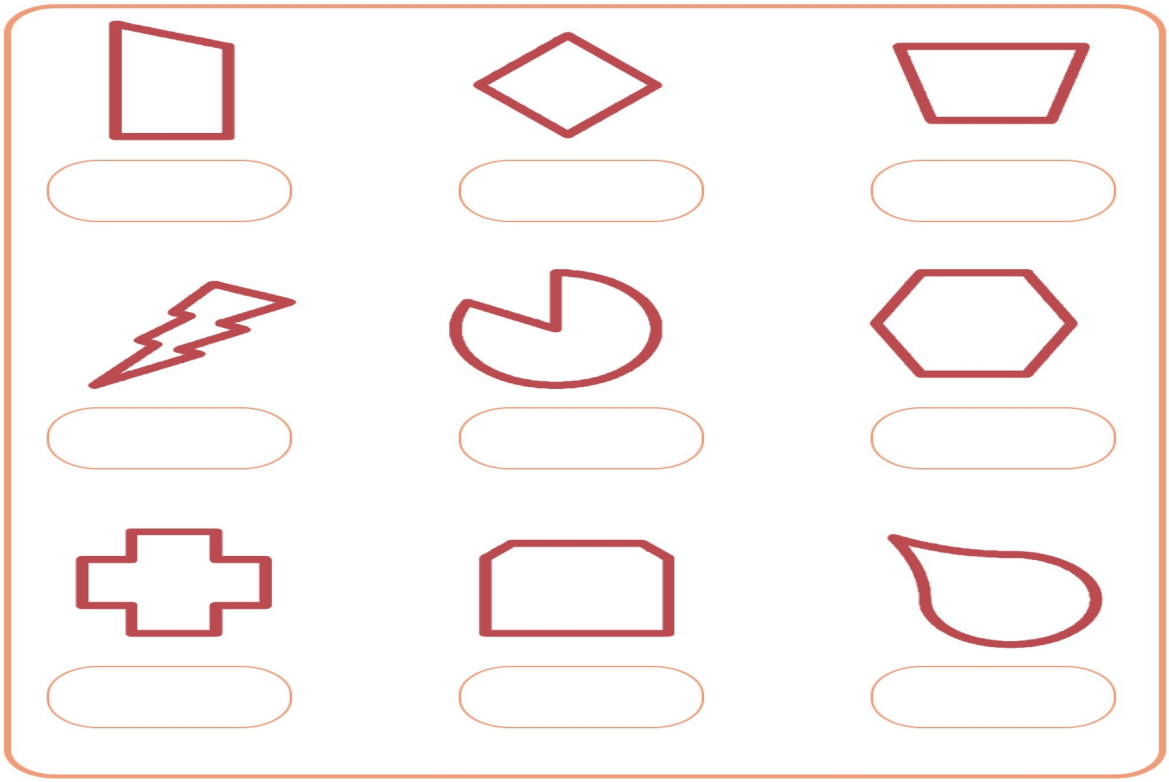

Find and draw all lines of symmetry for the following figures.
Write the number of lines of symmetry you found in the blank underneath the shape

Name: _____ Date: _____