Habitats

Name _____

Write these food chains in the correct order. Then write the name of one producer, one predator and one prey in each food chain.

1

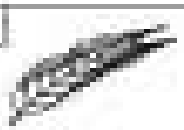
Wheat

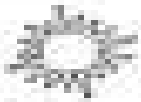
Sun

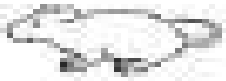
Mouse

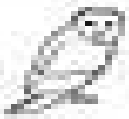
Owl

_____ → _____ → _____ → _____

Producer _____ Prey _____ Predator _____

2

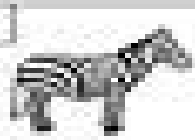
Zebra

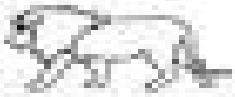
Lion

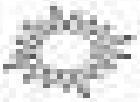
Sun

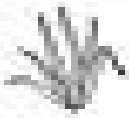
Grass

_____ → _____ → _____ → _____

Producer _____ Prey _____ Predator _____

3

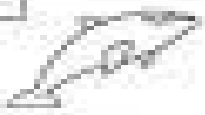
Dolphin

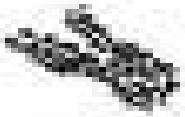
Seaweed

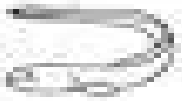
Eel

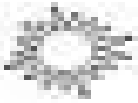
Sun

_____ → _____ → _____ → _____

Producer _____ Prey _____ Predator _____