NAME _____

WHAT'S MiSSiN9?

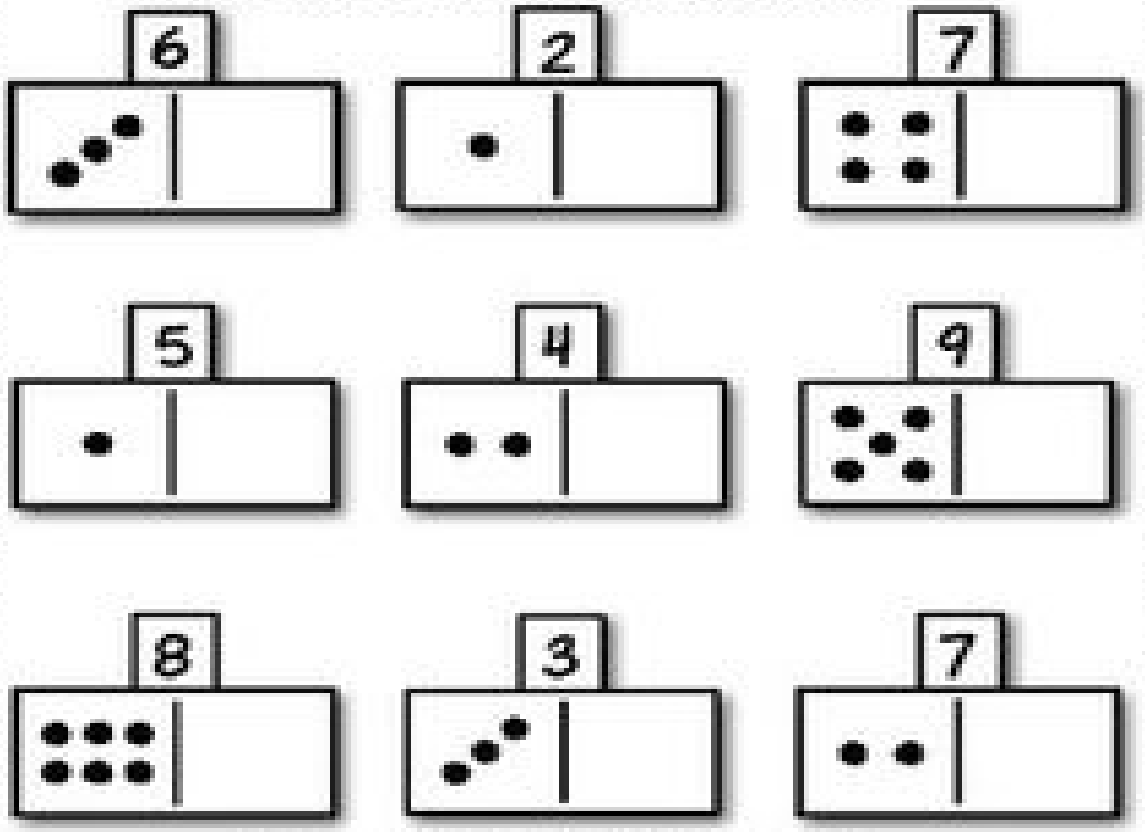

Directions: Look at the number above the domino. How many more dots are needed on the domino to get to that number? Draw and show.

Adaptive coloring to kids

Can you count by 2's?
Can you count by 5's?
Can you count by 10's?