NAME_____ PERIOD_____

# VALUE SCALE

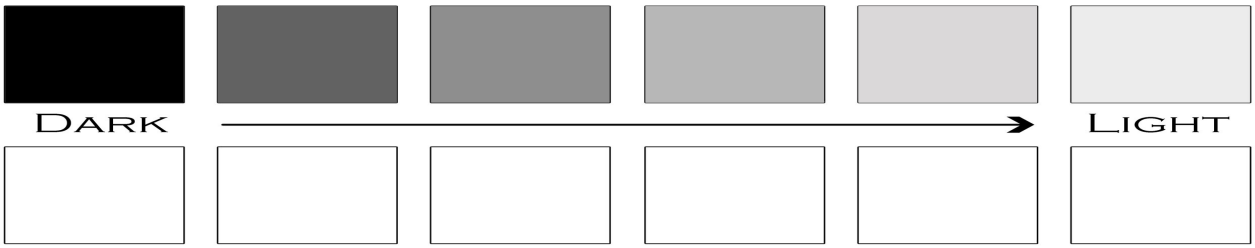


GRADIENT

Gradient:_____/10
Sphere:_____/10
Cube: _____/10
Cone: _____/10

Overall:_____/40

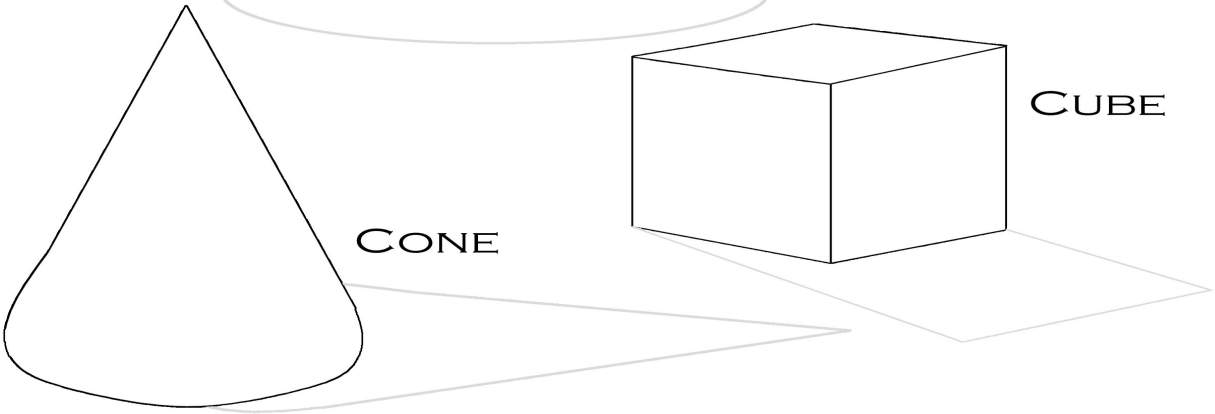

SPHERE

CUBE

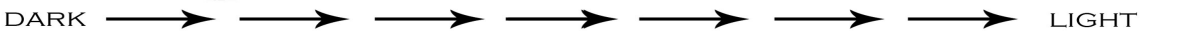

CONE