Name _____

Place Value

Counting tens and ones

Candy Counter

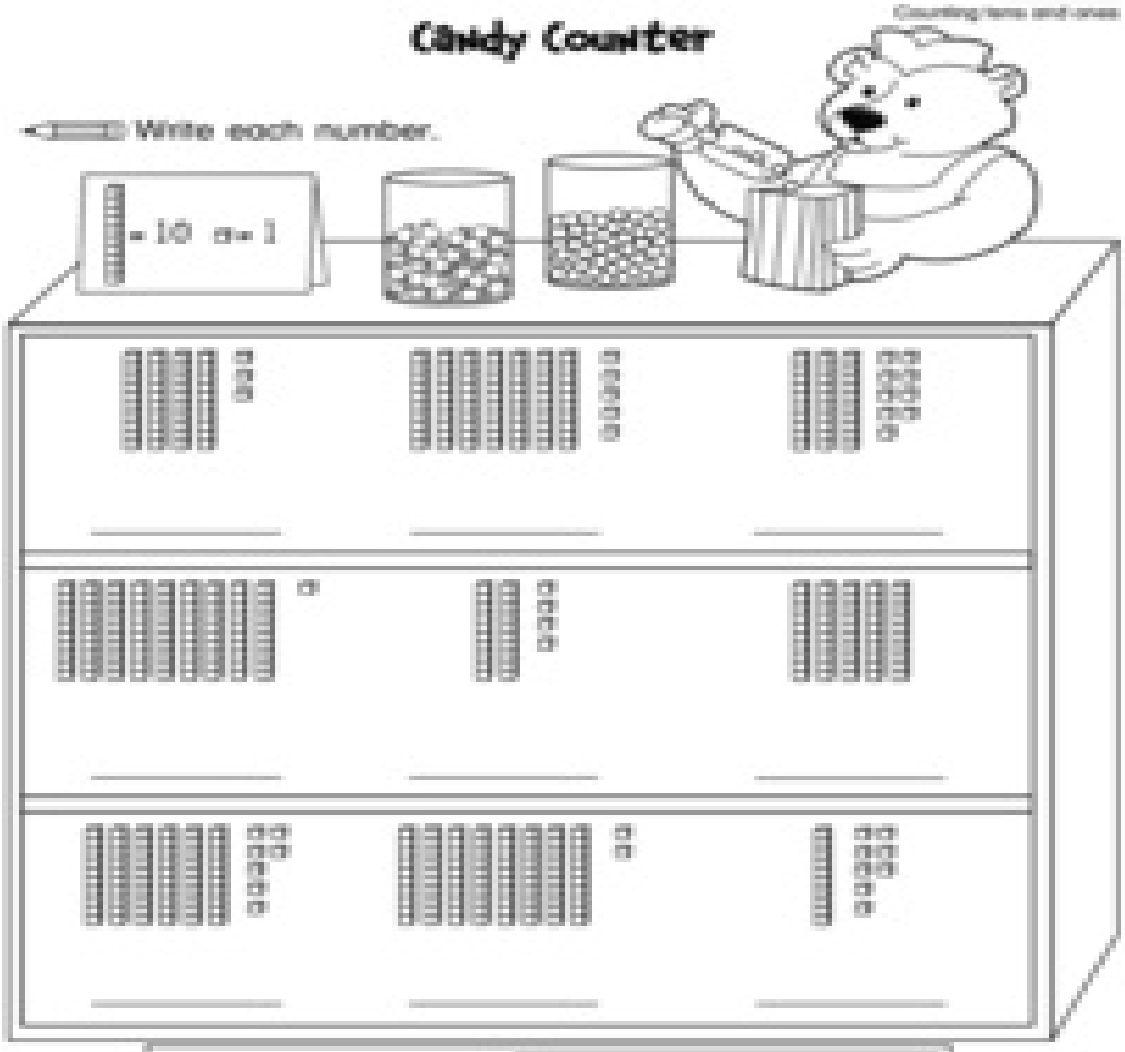

Write each number.

Bonus: Write the number 56. Use this code to show the number in tens and ones.

10 = 10 = 1