Using clocks

Write the time.

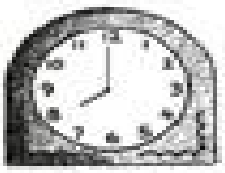

8 o'clock

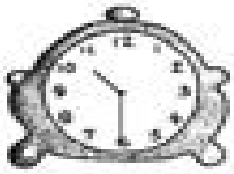

half past 10

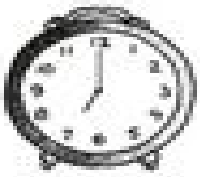

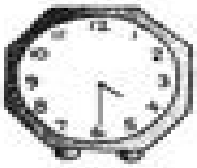

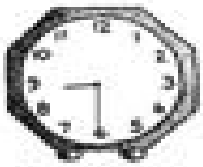

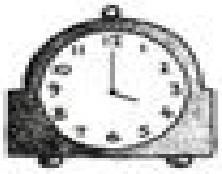

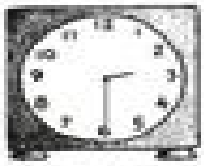

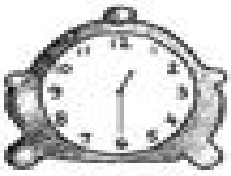

Draw the hands.

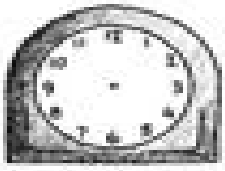

half past 7

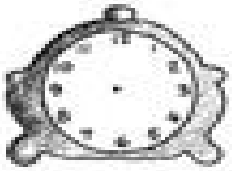

1 o'clock

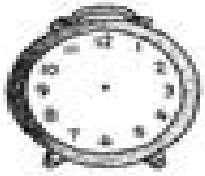

half past 9

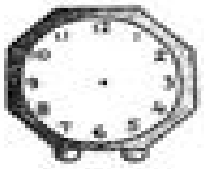

half past 6

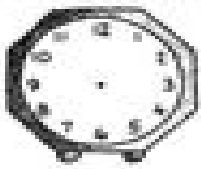

half past 1

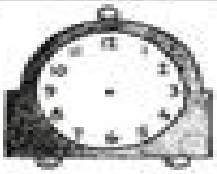

11 o'clock

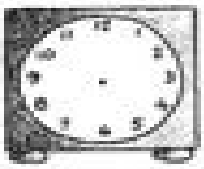

half past 8

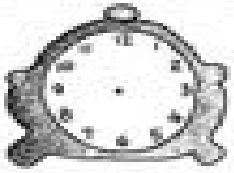

2 o'clock

© DK Publishing (2002) DK