Name _____ Tally, Graph, and Analyze

Data

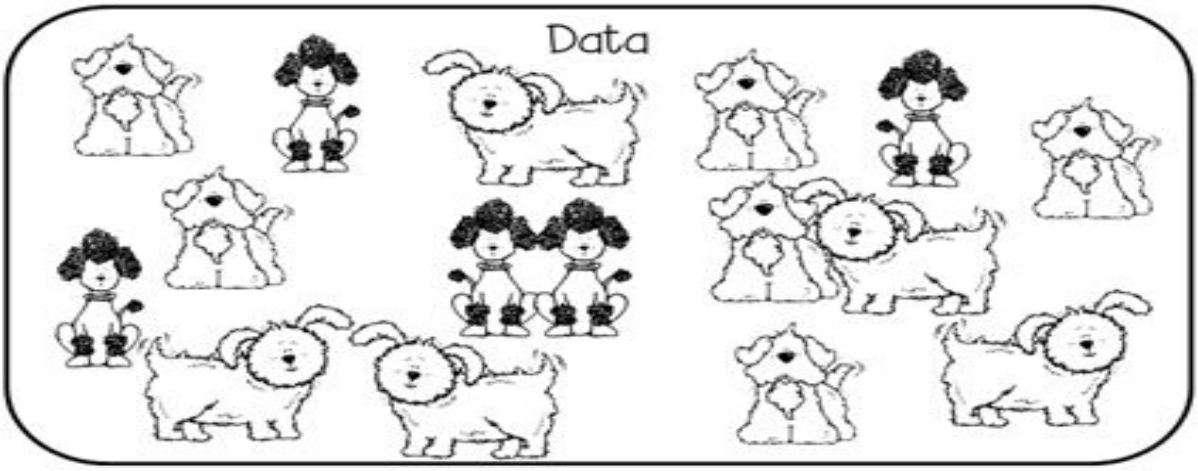

Tally what you see.

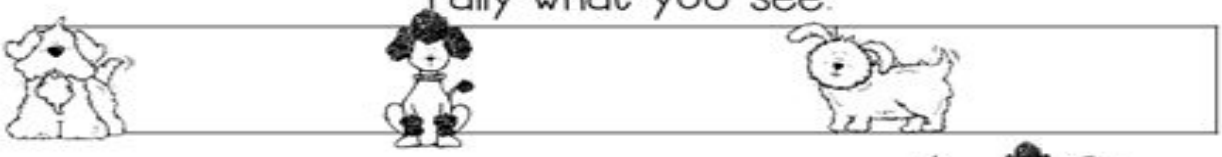

Graph the tallies.

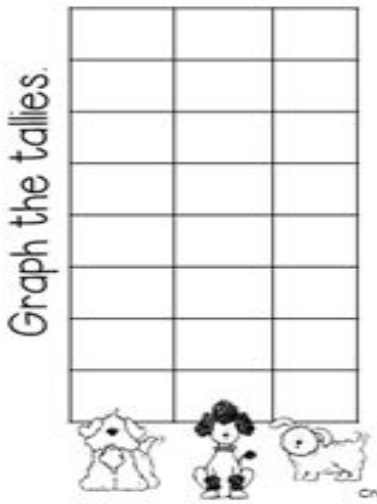

Circle your favorite: 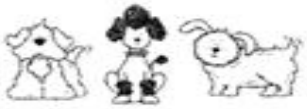

How many 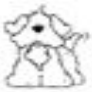 and 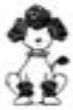 altogether?

_____ + _____ =_____

How many more 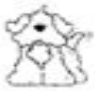 than 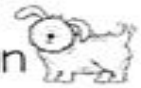 ?

_____ - _____ =_____

Created by © Karla Knight 2013 – A freebie from Teacher to the Core