Name: _____

Quarter Hours

Directions: Write the proper time shown on the clocks.

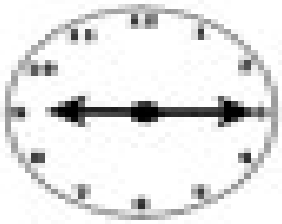

____:____ ____

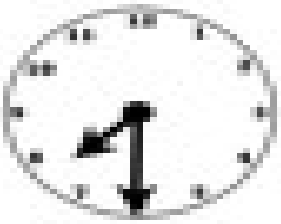

____:____ ____

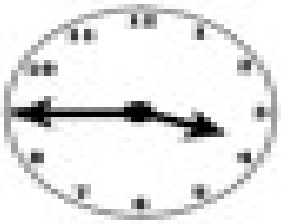

____:____ ____

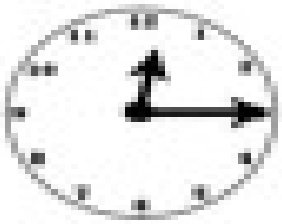

____:____ ____

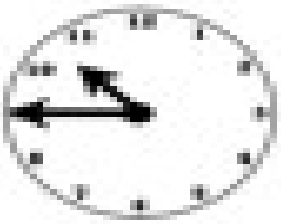

____:____ ____

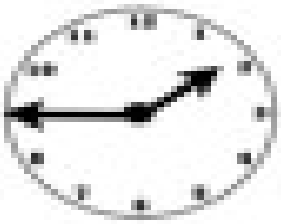

____:____ ____

Show this time on the clock.

7:45

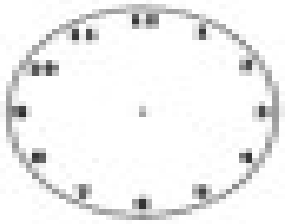

©www.HaveFunTeaching.com