Name : _____ Score : _____

Teacher : _____ Date : _____

Translation, Rotation, and Reflection

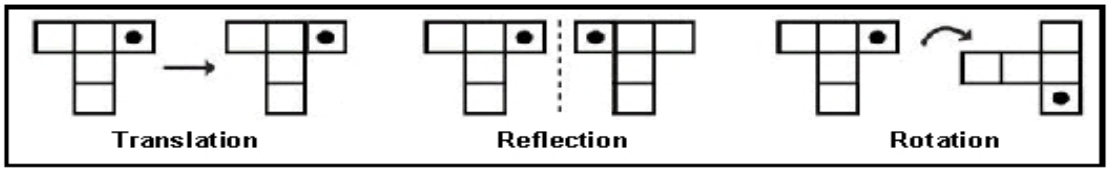

Identify each shape as translation, rotation, and reflection.

1) 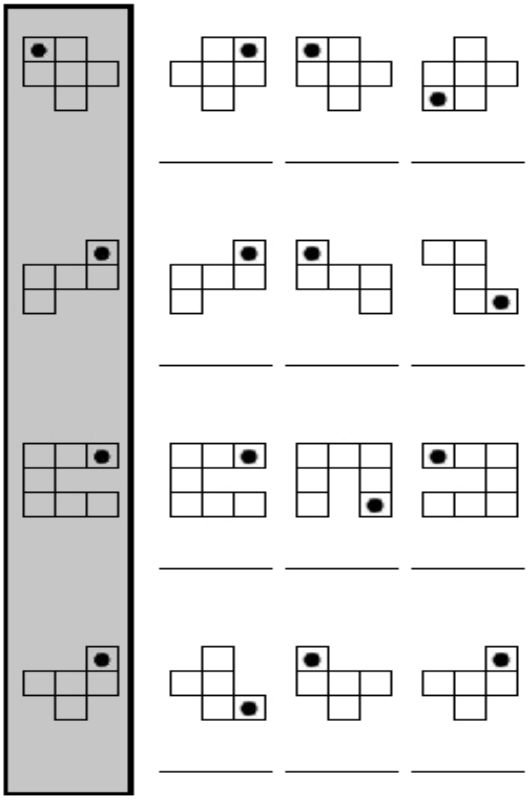

2) 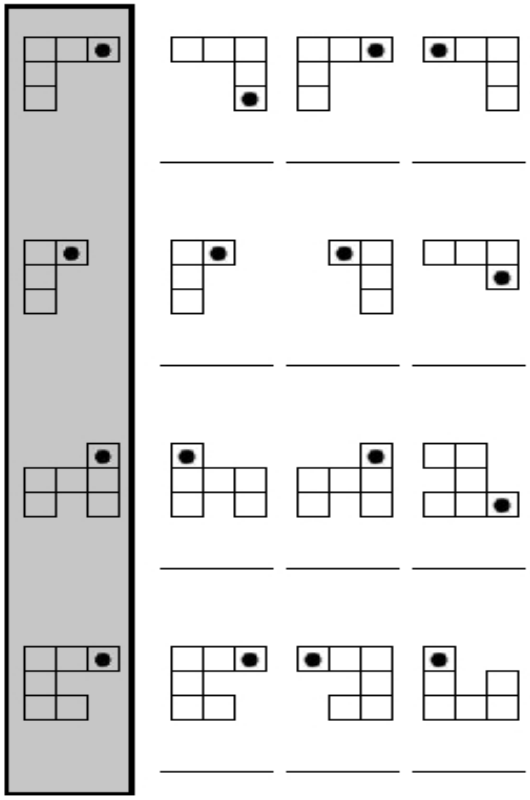

3)

4)

5) 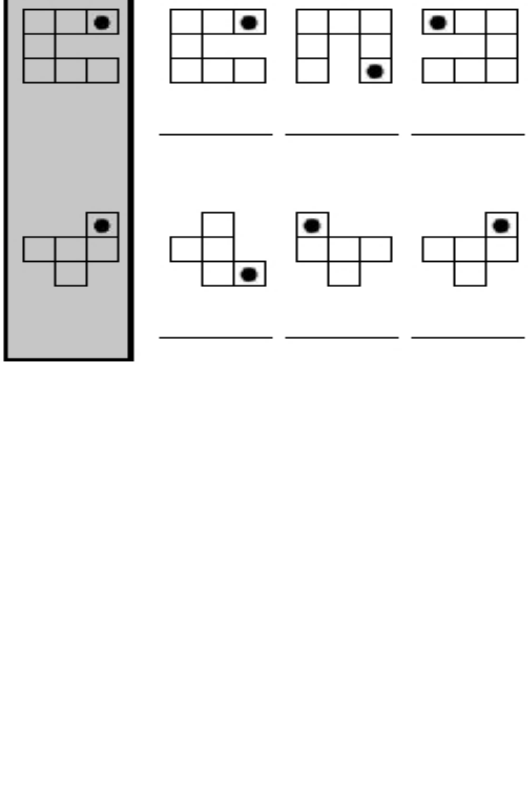

6) 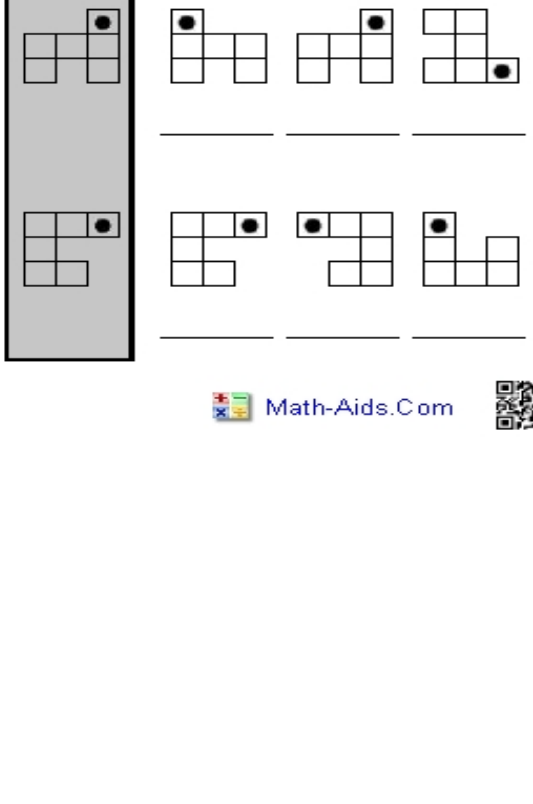

7)

8)

Math-Aids.Com