Name:

Count each group of coins. Match the correct price tag to it.

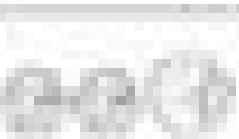	
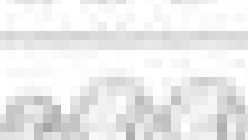	
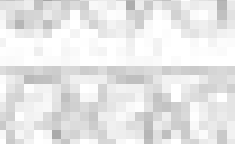	
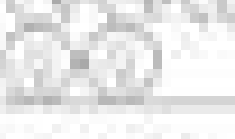	
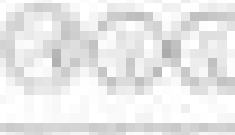	

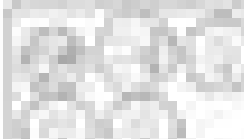	
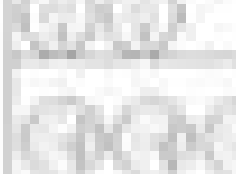	
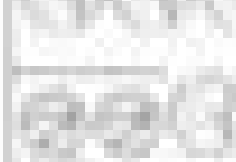	
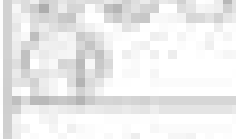	
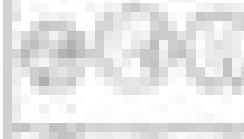	

30¢	8¢	20¢	10¢	7¢