
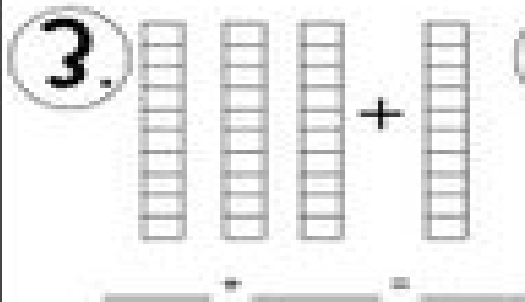
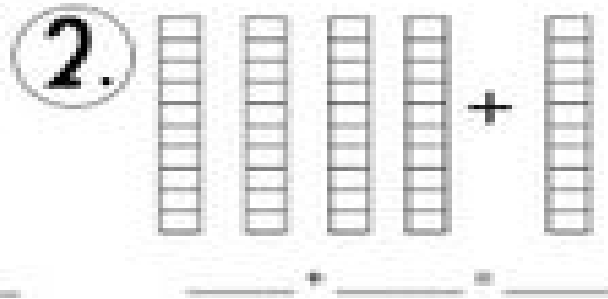





Adding Ten



5. $50 + 10 = \square$ $80 + 10 = \square$
 $10 + 10 = \square$ $70 + 10 = \square$