Name: _____

Count and write how many are in each box.

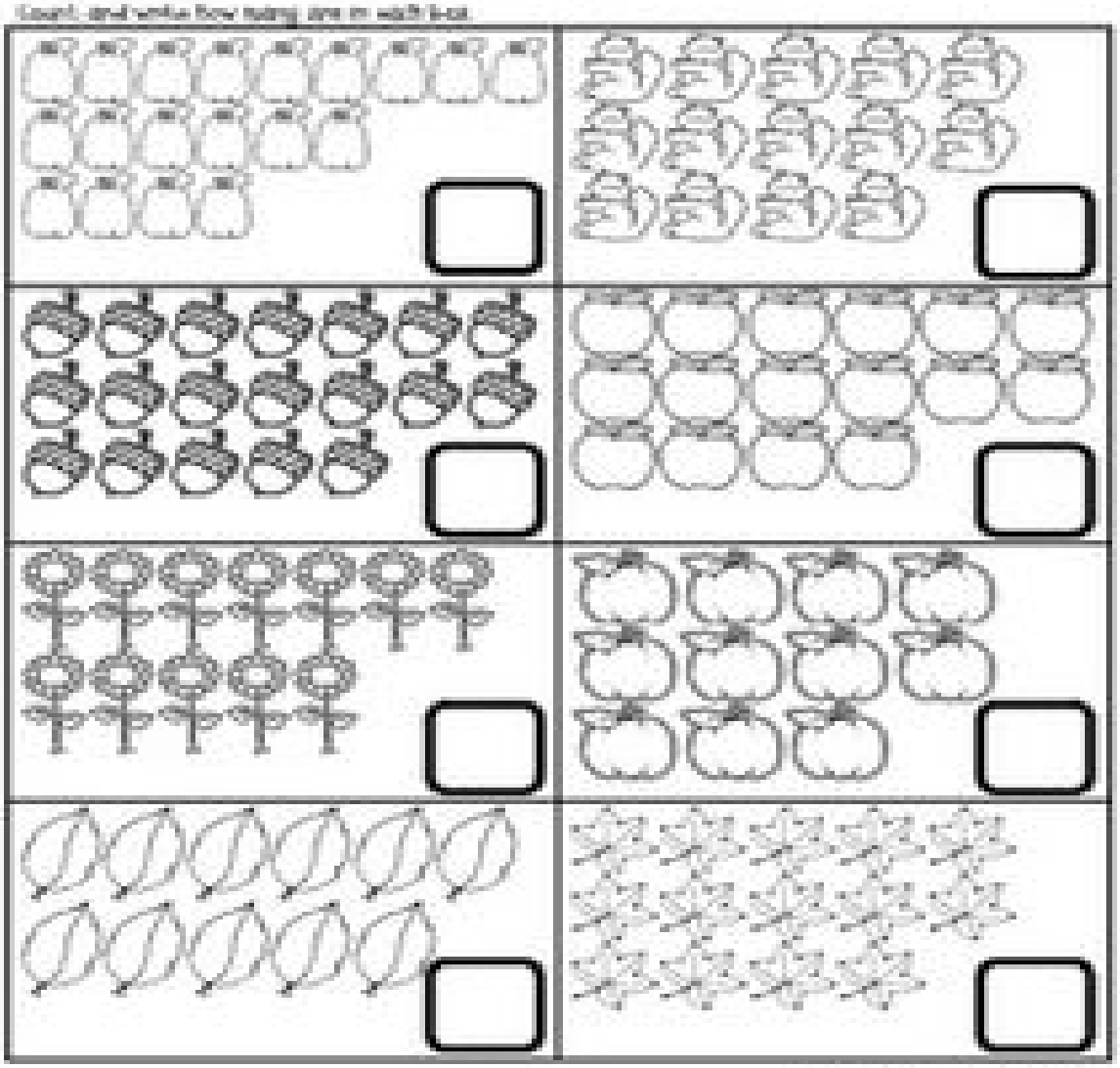

© Teacher Tools Plus – 2013