Telling Time

Name _____

Hours

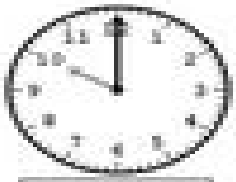

Write the correct time below each clock.

:

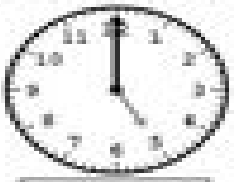

:

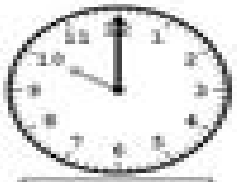

:

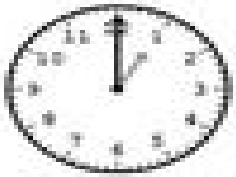

:

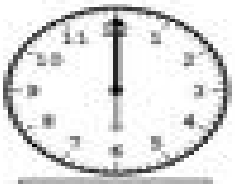

:

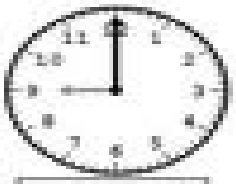

:

Draw the hour and minute hand to show the correct time.

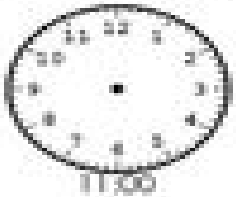

11:00

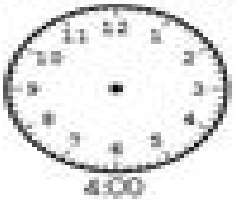

4:00

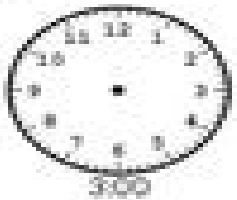

3:00

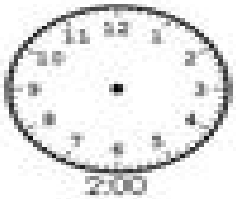

2:00

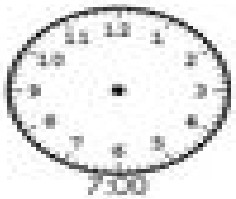

7:00

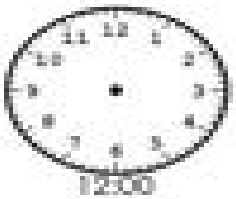

12:00