©Mrs. Vanessa Wang 2014

Name: _____

Skip Counting by 2

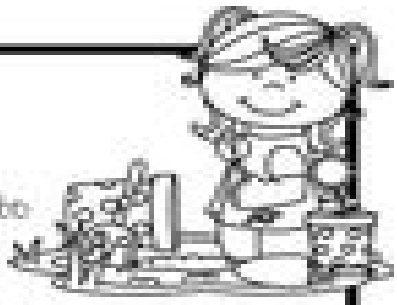

Write the missing numbers on the beets from 2 to 50.

2		6		10
	14		18	
	24			
				40
			48	