Name _____ Father's Day

Measurement: length

A Gift That Measures Up

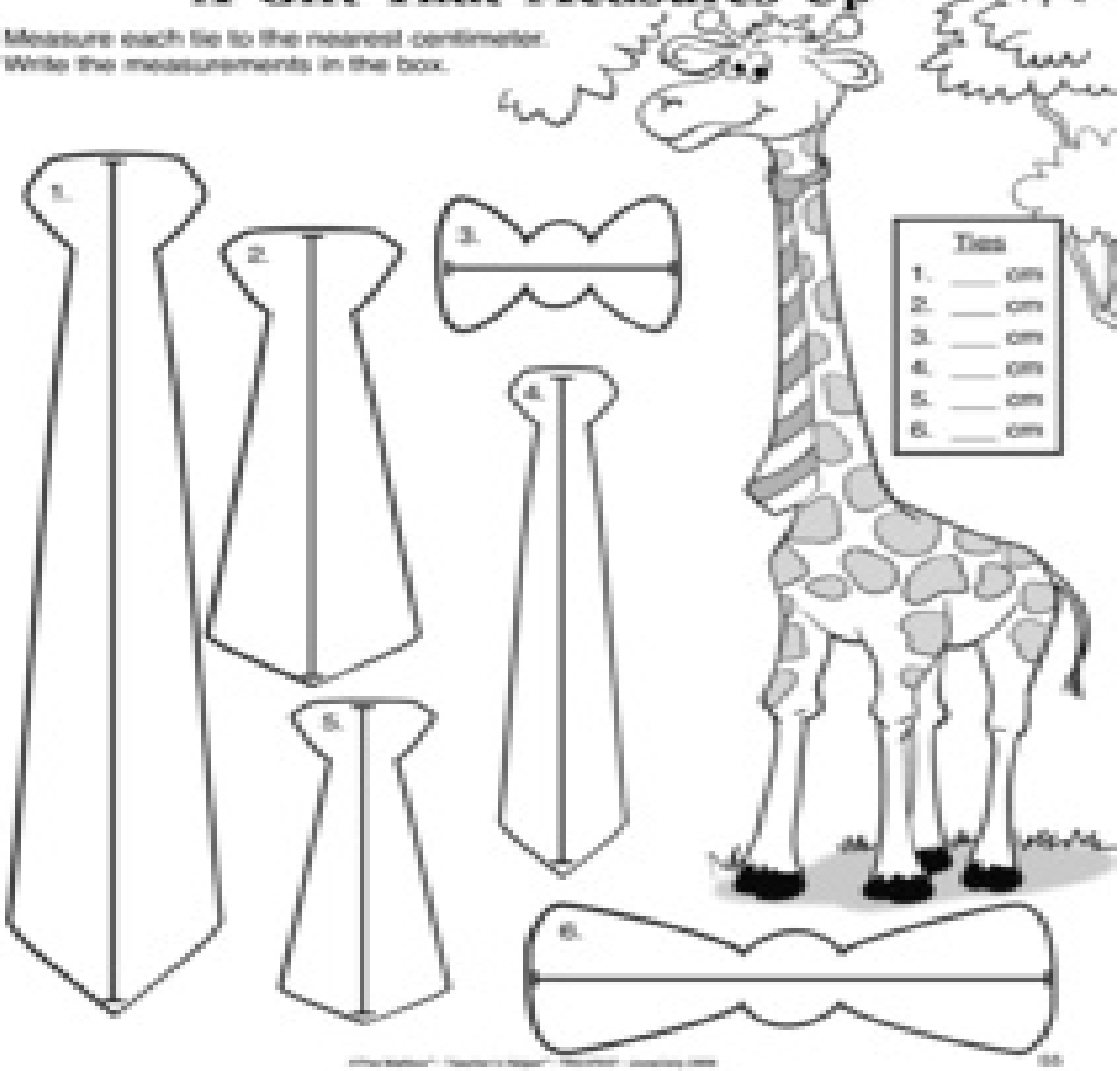

Measure each tie to the nearest centimeter.
Write the measurements in the box.

©The Walter F. Morris Co. Height™ Measure™ www.wfm.com