Name:

1.MD.B.3

Valen-time

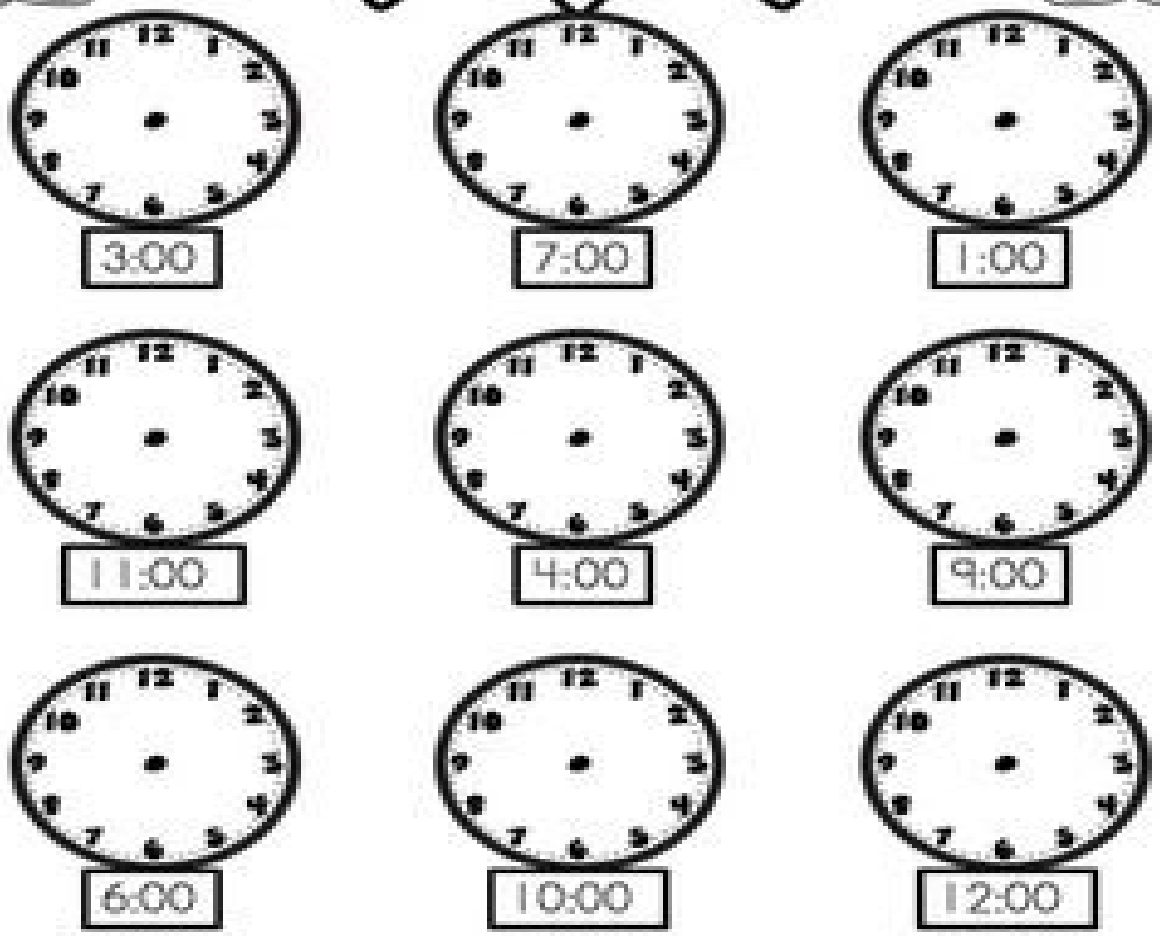

Draw the correct time on each clock.