Using bar graphs

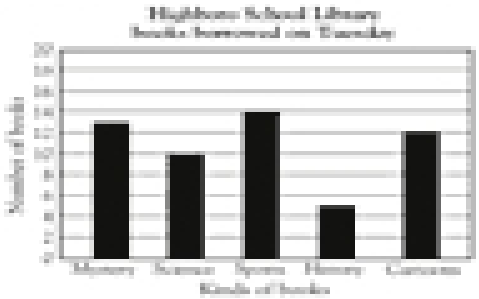

Use the graphs to answer the questions.

How many science books were borrowed on Tuesday? 10

How many more sports books were borrowed than history books?

14 − 5 = 9

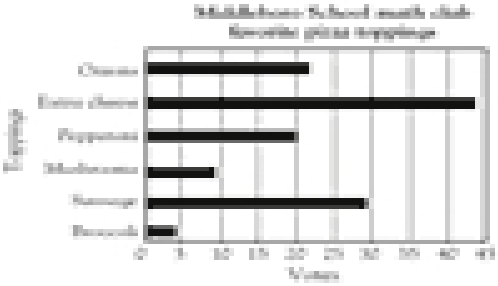

Use the graphs to answer the questions.

Which topping is the most popular?

Which topping got 8 votes?

About how many more votes did sausage receive than pepperoni?

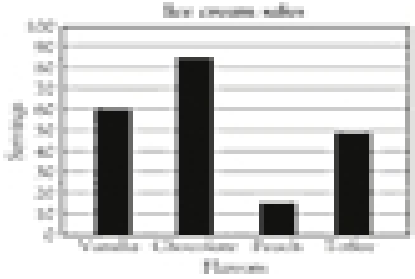

About how many servings of toffee ice cream were sold?

About how many more servings of chocolate were sold than vanilla?

Which flavor sold more than 40 servings but fewer than 50?

© DK Publishing (2010)