Name: _____ Date: _____

Read both clocks. Write how much time has elapsed.

START

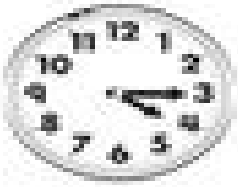

STOP

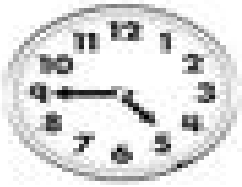

1. Elapsed Time: _____

START

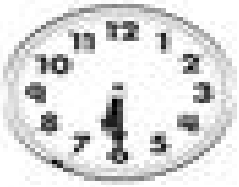

STOP

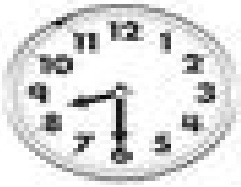

2. Elapsed Time: _____

START

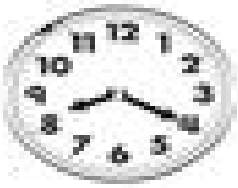

STOP

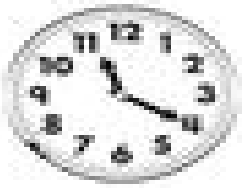

3. Elapsed Time: _____

START

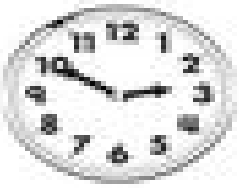

STOP

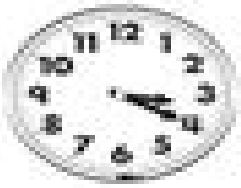

4. Elapsed Time: _____

START

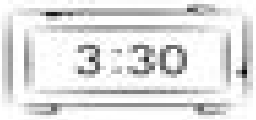

STOP

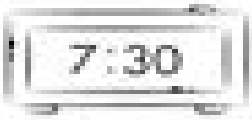

5. Elapsed Time: _____

START

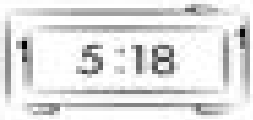

STOP

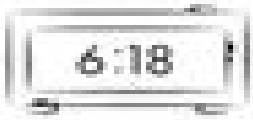

6. Elapsed Time: _____

START

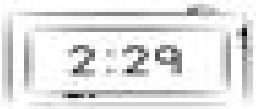

STOP

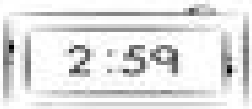

7. Elapsed Time: _____

START

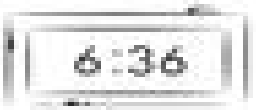

STOP

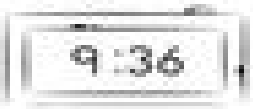

8. Elapsed Time: _____

More worksheets at: education.com/worksheets

© Learning Resources Inc.