Name: _____

Angles

Directions: Measure each angle using a protractor. Write the angle's measurement. Label the angles as acute, obtuse, right, or straight.

1. _____ _____

2. _____ _____

3. _____ _____

4. _____ _____

5. _____ _____

6. _____ _____

7. _____ _____

8. _____ _____

9. _____ _____

10. _____ _____

© www.HaveFunTeaching.com