


Activity 1


Write the number of dots in each box.

10


10



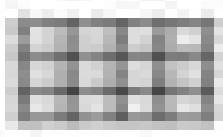
10




10




10




10




10




10




10




10



10



10



10

