3. Read the value indicated by each pointer.

(a) 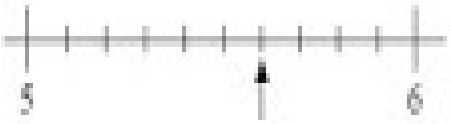

(b) 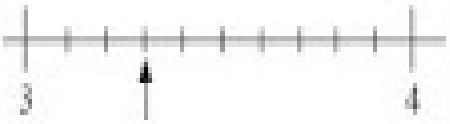

(c) 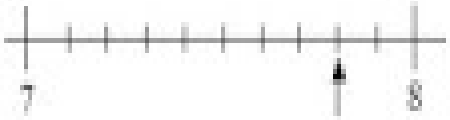

(d) 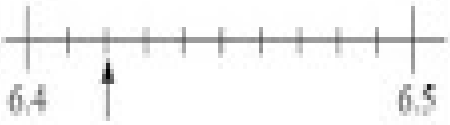

(e) 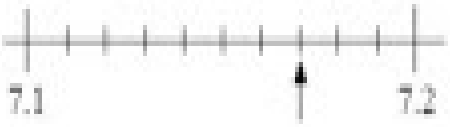

(f) 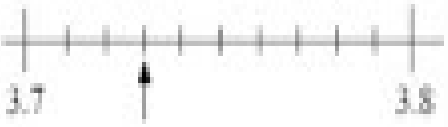

(g) 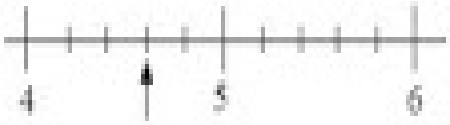

(h) 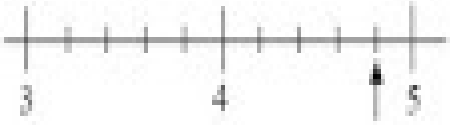

(i) 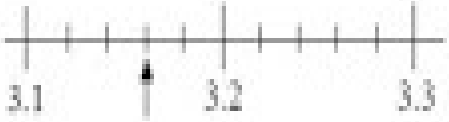

(j) 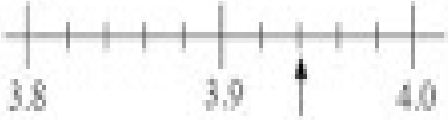

(k) 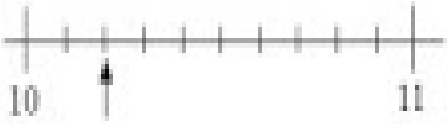

(l) 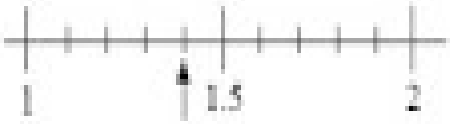

4. On a copy of the scale, mark as accurately as possible the given value.

(a) 4.6 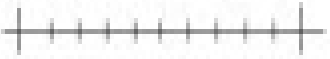

(b) 10.4 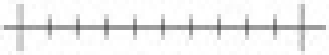