Name: _____ Date: _____ 3.OA.6

Understanding Division

Directions: Use an unknown factor problem to find the quotient.

42 ÷ 6 = ? ___ x ___ = ___

54 ÷ 9 = ? ___ x ___ = ___

72 ÷ 9 = ? ___ x ___ = ___

35 ÷ 5 = ? ___ x ___ = ___

64 ÷ 8 = ? ___ x ___ = ___