Name: _____

Can you tell the time to the nearest quarter hour?
Worksheet 4

1 2 3 4

5 6 7 8

9 10 11 12