Name: _____

Make Tens to Solve

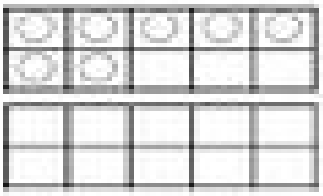

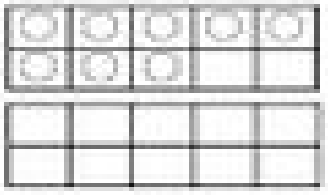

7 + 6 = _____

10 + _____ = _____

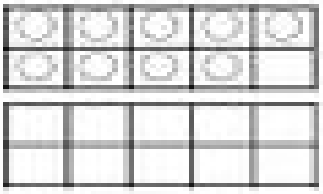

8 + 4 = _____

10 + _____ = _____

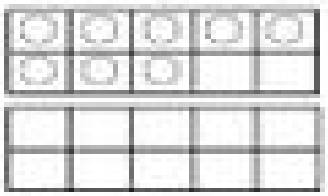

9 + 7 = _____

10 + _____ = _____

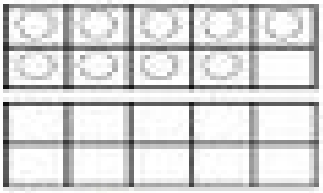

8 + 8 = _____

10 + _____ = _____

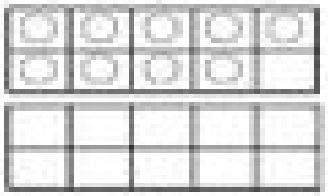

9 + 5 = _____

10 + _____ = _____

9 + 8 = _____

10 + _____ = _____

Kids Worksheets Voucher