Name _____

Legs Addition

Count the number of legs, write underneath and complete the addition sum.

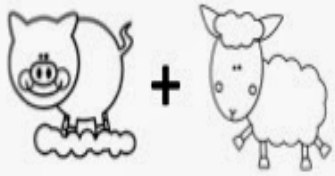

+ = ☐

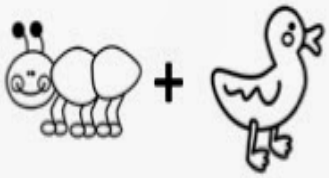

+ = ☐

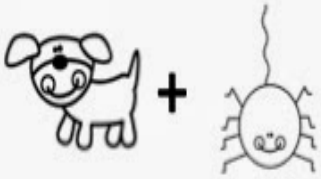

+ = ☐

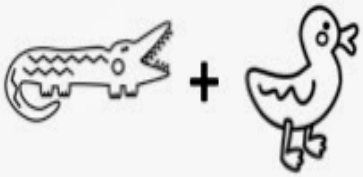

+ = ☐

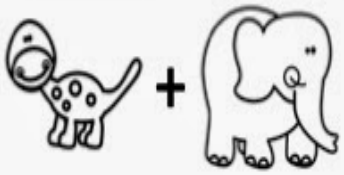

+ = ☐

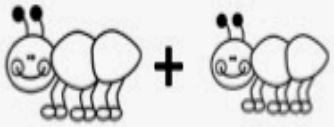

+ = ☐

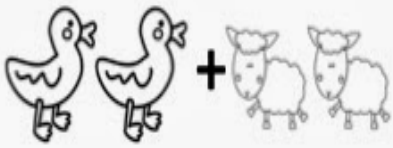

+ = ☐

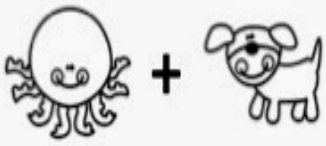

+ = ☐

© Alison Hislop