Name: _____ Date: _____

# Using Place Value to Round Numbers

Use the number line to help you round the numbers to the nearest 10.

1. 79 --> _____

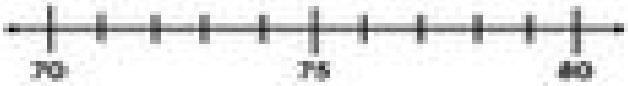


2. 21 --> _____

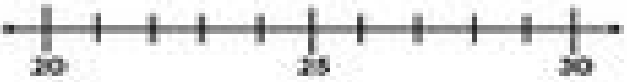


3. 45 --> _____

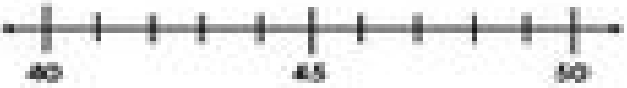


4.

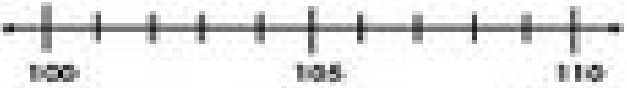

108 --> _____

Use the number line to help you round the numbers to the nearest 100.

1.

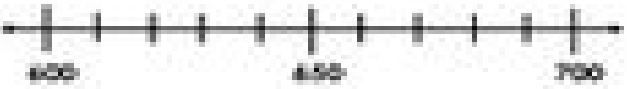

617 --> _____

2.

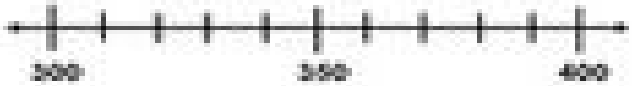

391 --> _____

3.

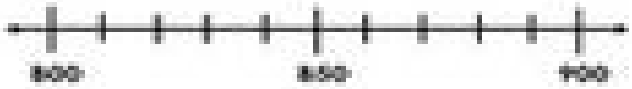

908 --> _____

4.

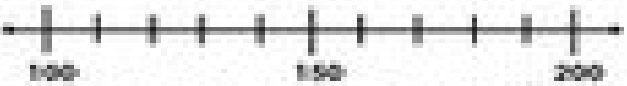

157 --> _____

On the back of this page, write about how you round numbers to the nearest ten. (LUST)