K.OA.A.4

Name:

Making 10!

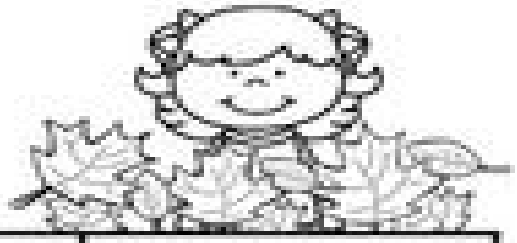

Count how many more to make 10.
Write the number to make 10.

4 + ☐ = 10	7 + ☐ = 10	3 + ☐ = 10
6 + ☐ = 10	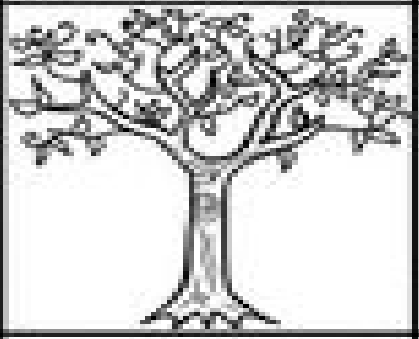	5 + ☐ = 10
9 + ☐ = 10	2 + ☐ = 10	8 + ☐ = 10