Making Change Name: _____

Subtract the total of each set of coins from $1.00. Write the amount of change.

	Your Change
1. 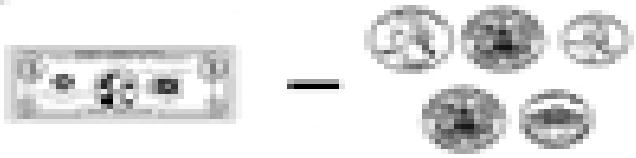	19¢
2. 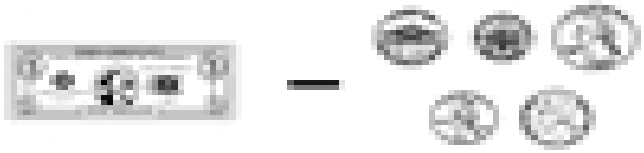	____¢
3. 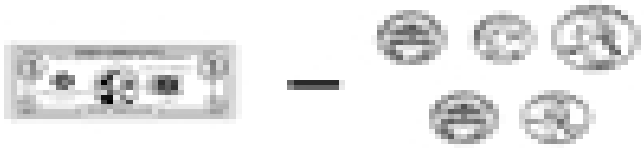	____¢
4. 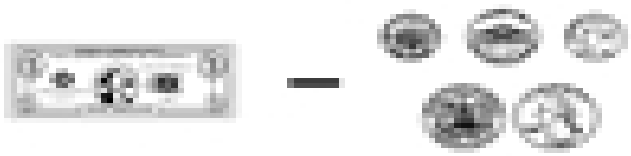	____¢
5. 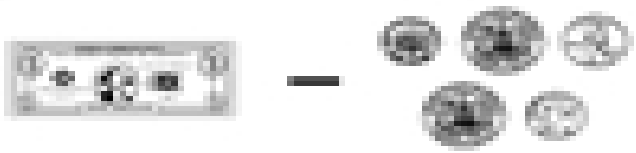	____¢