Write each missing number.

1				5
6				10
11				15
16				20
21				25
26				30

WWW.Worksheetfun.com