Doubles

Name _____ Date _____

2	+	2	=	
3	+	3	=	
4	+	4	=	
5	+	5	=	
6	+	6	=	
7	+	7	=	

www.worksheetfun.com