Name _____ Date _____

8					
7					
6					
5					
4					
3					
2					
1					
	triangle	square	rhombus	trapezoid	hexagon

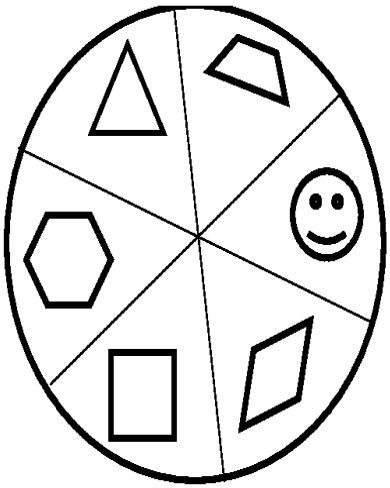

spin & graph pattern blocks

What shape has more?

_____

What shape has less?

_____