name: _____ date: _____

Coin Caterpillars

Color the coins of each caterpillar. Then count how much each caterpillar is worth. Use the lines under the coins to add the money. Write the total on the line.

1. 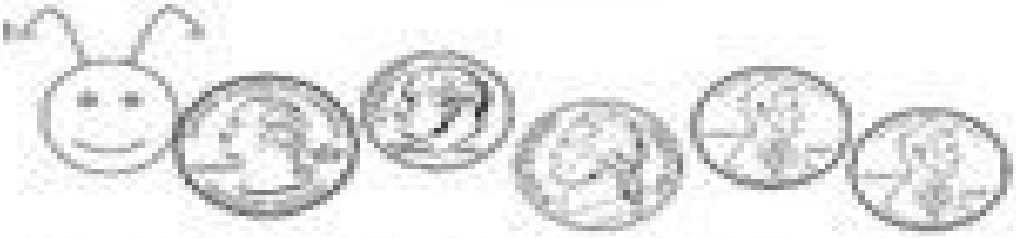

_____ ¢

2. 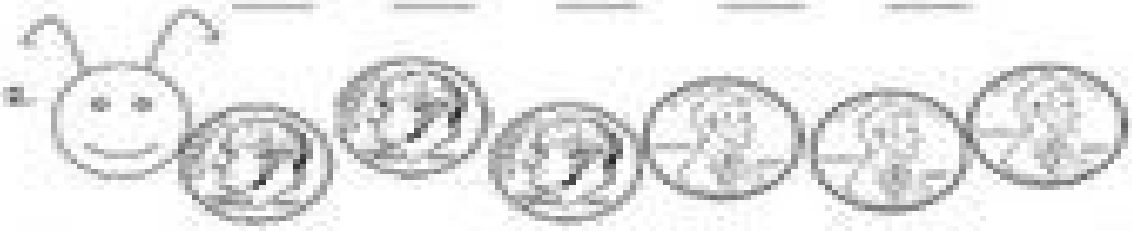

_____ ¢

3. 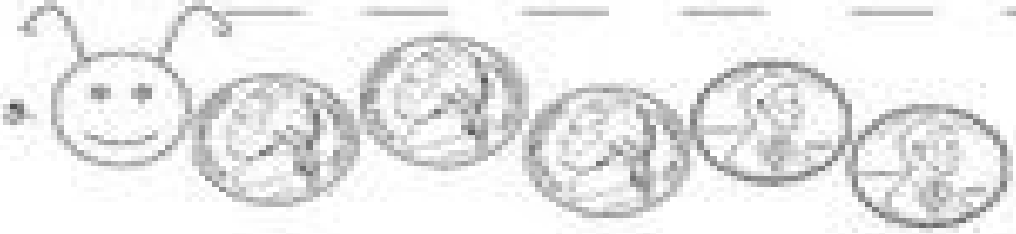

_____ ¢

4. 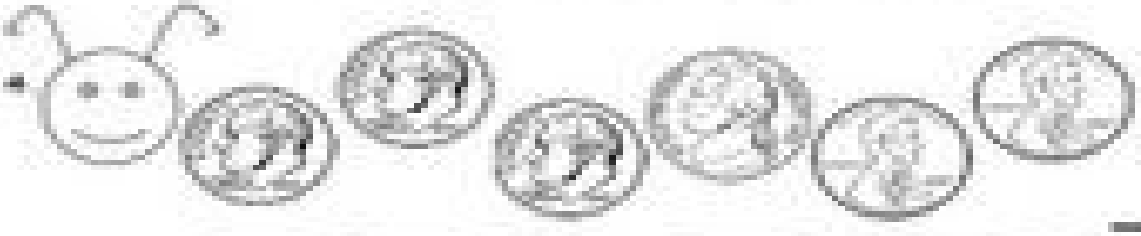

_____ ¢