Name_____ Date_____

Before & After Math

Fill in the blanks with the missing numbers

	5	
	19	
	6	
	12	
	15	
	4	
	11	
	17	
	13	
	2	
	6	
	16	

Kaleen Pritchett 2013