Name: _____ Wednesday

Math Practice: Understand Patterns (3.OA.9)

Study the function machine. Find the output.

8 ⇒ [+ 15] ⇒ __

21 ⇒ [+ 32] ⇒ __

86 ⇒ [-17] ⇒ __

42 ⇒ [+ 25] ⇒ __

35 ⇒ [- 30] ⇒ __

39 ⇒ [-13] ⇒ __

Study the function machine. Find the input.

__ ⇒ [+ 3] ⇒ 43

__ ⇒ [+ 20] ⇒ 62

__ ⇒ [-14] ⇒ 28

__ ⇒ [+ 18] ⇒ 20

__ ⇒ [-26] ⇒ 48

__ ⇒ [-1] ⇒ 19

Study the function machine. What might be the rule?

6 ⇒ [_____] ⇒ 12

7 ⇒ [_____] ⇒ 21

18 ⇒ [_____] ⇒ 27

15 ⇒ [_____] ⇒ 30

23 ⇒ [_____] ⇒ 69

30 ⇒ [_____] ⇒ 17

Created by E. Gent ©2013