Name _____ Graphing

Different Butterflies

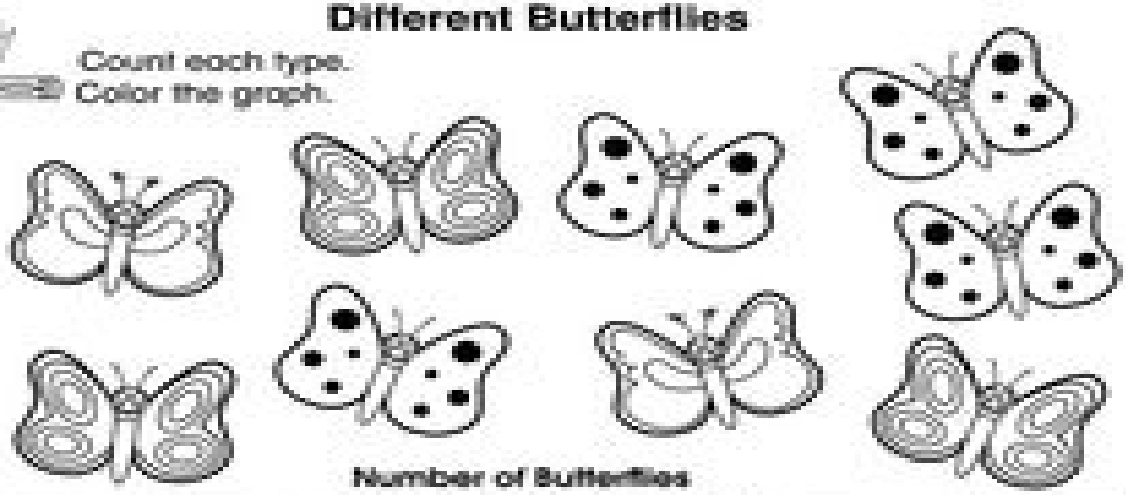

Count each type.
Color the graph.

Number of Butterflies

Butterfly Type					

Write.

How many? _____

How many? _____

Circle.

Which has more?

Which has fewer?