Name Date

# PLACE VALUE - HUNDREDS, TENS AND ONES 1

Help Flame Salamander to count the balloons.

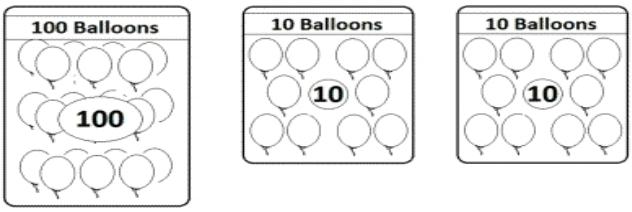


_____ balloons

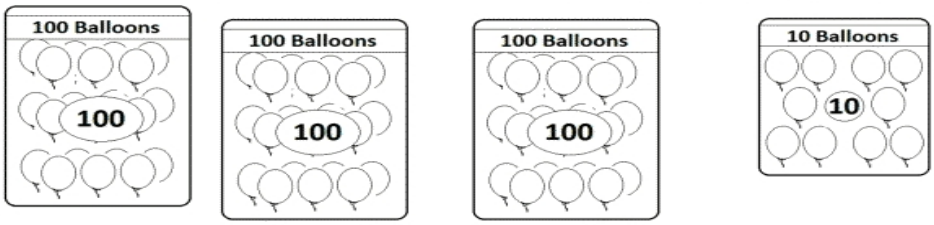


_____ balloons

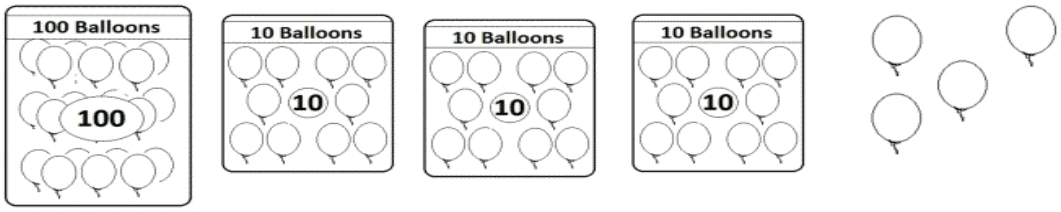


_____ balloons

©2010-2011 Math Salamanders Ltd.
MATH-SALAMANDERS.COM