Estimating and Measuring Angles (A)

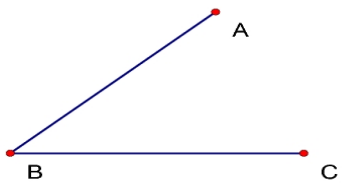

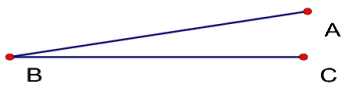

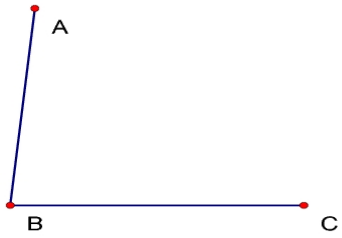

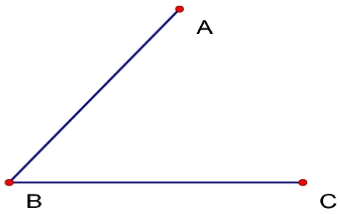

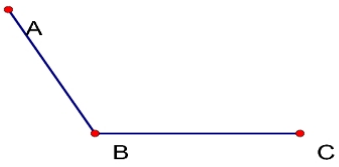

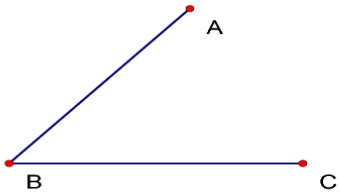

Instructions: Estimate then measure each angle below.

Free Math Worksheets at http://www.math-drills.com