Name : _____

Time Worksheet: Match clocks and times

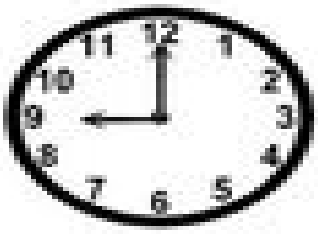

What time is shown? Mark with X in the box of the correct time.

- ☐ 6:00
- ☐ 7:00
- ☐ 8:00
- ☐ 9:00

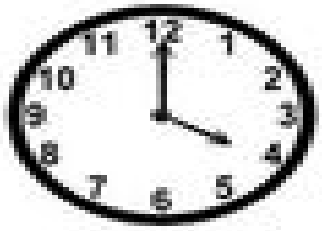

- ☐ 2:00
- ☐ 3:00
- ☐ 4:00
- ☐ 5:00

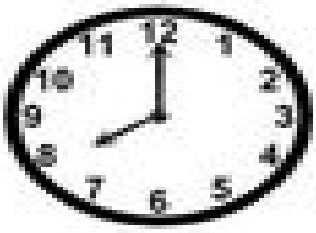

- ☐ 7:00
- ☐ 8:00
- ☐ 9:00
- ☐ 10:00

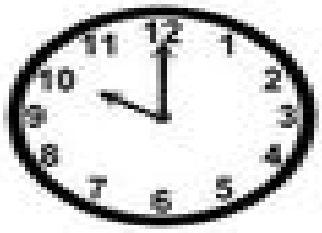

- ☐ 7:00
- ☐ 8:00
- ☐ 9:00
- ☐ 10:00

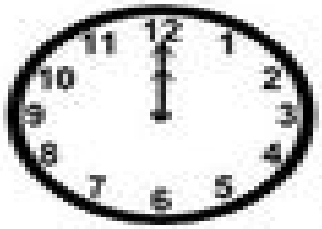

- ☐ 11:00
- ☐ 12:00
- ☐ 13:00
- ☐ 14:00

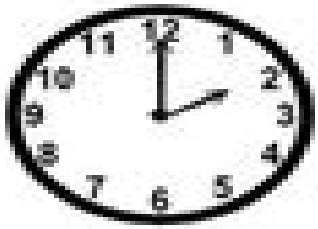

- ☐ 1:00
- ☐ 2:00
- ☐ 3:00
- ☐ 4:00

Copyright © www.earlychildhoodworksheets.com All right reserved.