Name_____

10 Less and 10 More

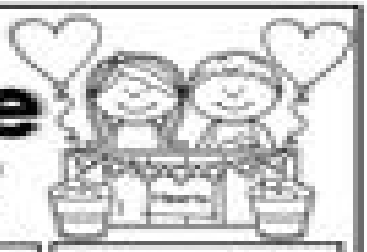

Directions: Look at the number at the top of each candy. Write 10 less on the left and 10 more on the right. The first one has been done for you.

34	77	23	68
24 44			

50	81	67	43

39	21	79	52

13	74	23	90

88	100	42	63

© Anna Partridge • The Partridge Gang 2014