Name:_____

CCSS 2.NBT.3 Read and write numbers to 1000 using base-ten numerals, number names, and expanded form.

Place Value Blocks

Directions: Write the number shown by the blocks using digits.

1. 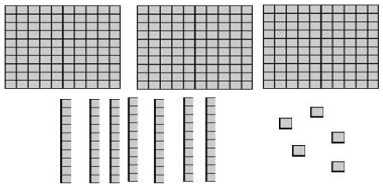

375

2. 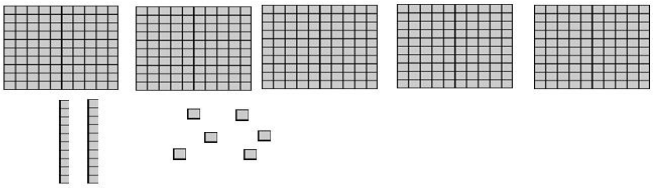

3. 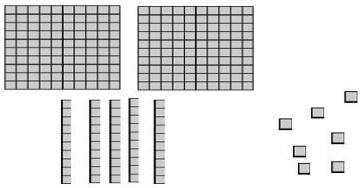

4. 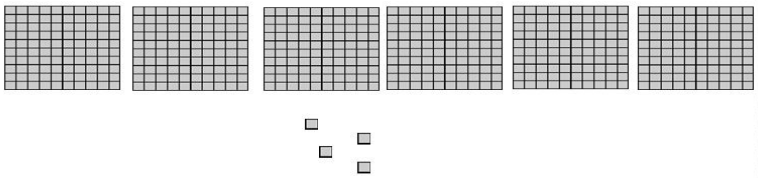

____ I double checked my work.

© www.2ndgradeworksheets.net