Name: _____

# What Kind of Angle?

**Directions:** Use a protractor to measure the angles shown for each example. Write whether the angle is acute, right, obtuse, or straight.

| | | |
|---|---|---|
| 1. 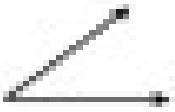 _____ ° _____ | 2. 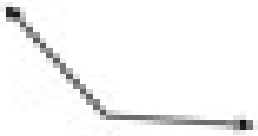 _____ ° _____ | 3. 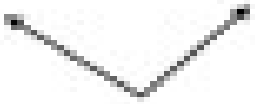 _____ ° _____ |
| 4. 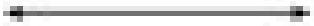 _____ ° _____ | 5. 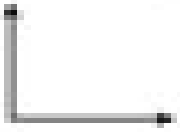 _____ ° _____ | 6. 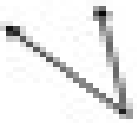 _____ ° _____ |
| 7. 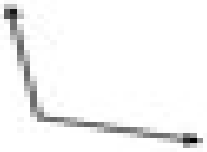 _____ ° _____ | 8. 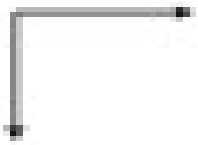 _____ ° _____ | 9. 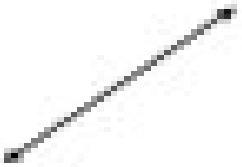 _____ ° _____ |

©www.mywallforteaching.com