Name: _____

What Kind of Angle?

Directions: Use a protractor to measure the angles shown for each example. Write whether the angle is acute, right, obtuse, or straight.

1. 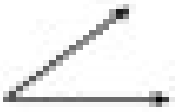 _____ ° _____	2. 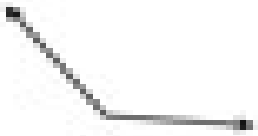 _____ ° _____	3. 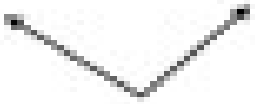 _____ ° _____
4. 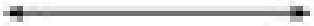 _____ ° _____	5. 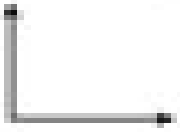 _____ ° _____	6. 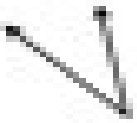 _____ ° _____
7. 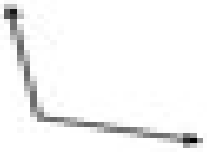 _____ ° _____	8. 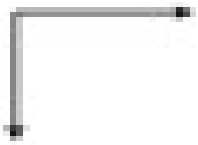 _____ ° _____	9. 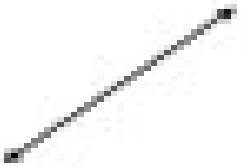 _____ ° _____

©www.mywallforteaching.com