Name : _____ Score : _____

Teacher : _____ Date : _____

Solving Right Triangles

Find the side indicated by a variable. Round to the nearest tenth.

1) f = _____

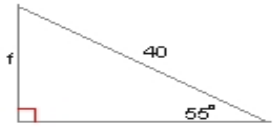

2) y = _____

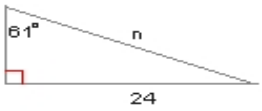

3) o = _____

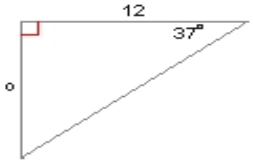

4) o = _____

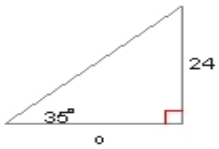

5) j = _____

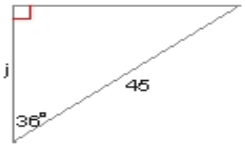

6) v = _____

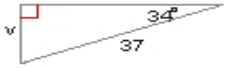

7) v = _____

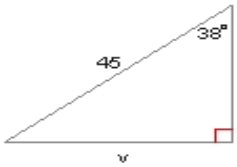

8) f = _____

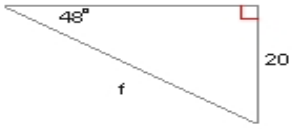

Math-Aids.Com