Name _____

Dr. Seuss Math

Write the number of Seuss characters for each box. Circle the set with the greater number of creatures on each line.

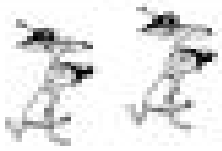 ____	____ 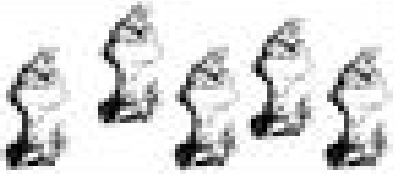
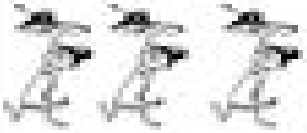 ____	____ 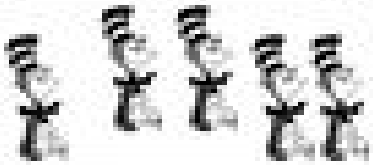
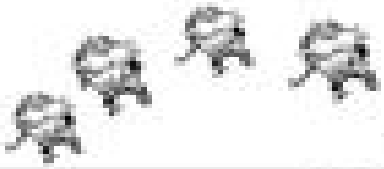 ____	____ 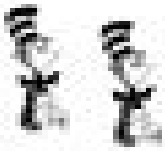
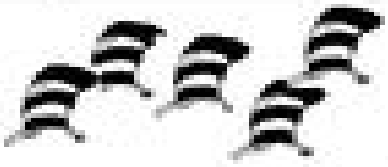 ____	____ 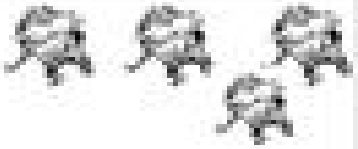
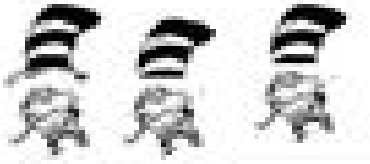 ____	____ 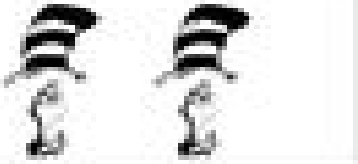